Surname	Centre Number	Candidate Number
First name(s)		0

GCSE

C111U20-1

Z22-C111U20-1

TUESDAY, 7 JUNE 2022 – AFTERNOON

GEOGRAPHY A – Component 2

Environmental and Developmental Issues

1 hour

For Examiner's use only		
Question	**Maximum Mark**	**Mark Awarded**
either 1	**34**	
or 2	**34**	
SPaG	**4**	
either 3	**16**	
or 4	**16**	
Total	**54**	

C111U201
01

ADDITIONAL MATERIALS

In addition to this paper you may use a calculator and a ruler if required.

INSTRUCTIONS TO CANDIDATES

Use black ink or black ball-point pen. Do not use gel pen or correction fluid.

You may use a pencil for graphs and diagrams only.

Write your name, centre number and candidate number in the spaces at the top of this page.

Answer **one** question in Section A.

Answer **one** question in Section B.

Additional space is provided for some questions within the booklet (if required). If further space is required for any question, you should use the lined page(s) at the end of this booklet. The question number(s) should be clearly shown.

INFORMATION FOR CANDIDATES

The number of marks is given in brackets [ ] at the end of each question.

Your ability to spell, punctuate and use grammar and specialist terminology accurately will be assessed in your answer to question **1**(d) or **2**(d)(ii).

JUN22C111U20101

© WJEC CBAC Ltd.

Examiner only

SECTION A: CORE THEMES

Answer **one** question in this section.

Choose **either** Question 1 (Theme 5: Weather, Climate and Ecosystems) **or** Question 2 (Theme 6: Development and Resource Issues).

THEME 5: Weather, Climate and Ecosystems

1. (a) (i) Complete the paragraph which describes the differences between weather and climate. Choose your answers from the box below. [3]

atmosphere	precipitation	short	long	air
clouds	climate	forecast	quaternary	

Weather is the day to day changes in the ..... . It includes changes in temperature, ... , sunshine and wind. The climate describes the average conditions of a place over a ..... period of time.

(ii) Describe the conditions associated with maritime and continental climates on the UK. [4]

Maritime

.....

.....

.....

.....

Continental

.....

.....

.....

.....

© WJEC CBAC Ltd.

Examiner only

(iii)

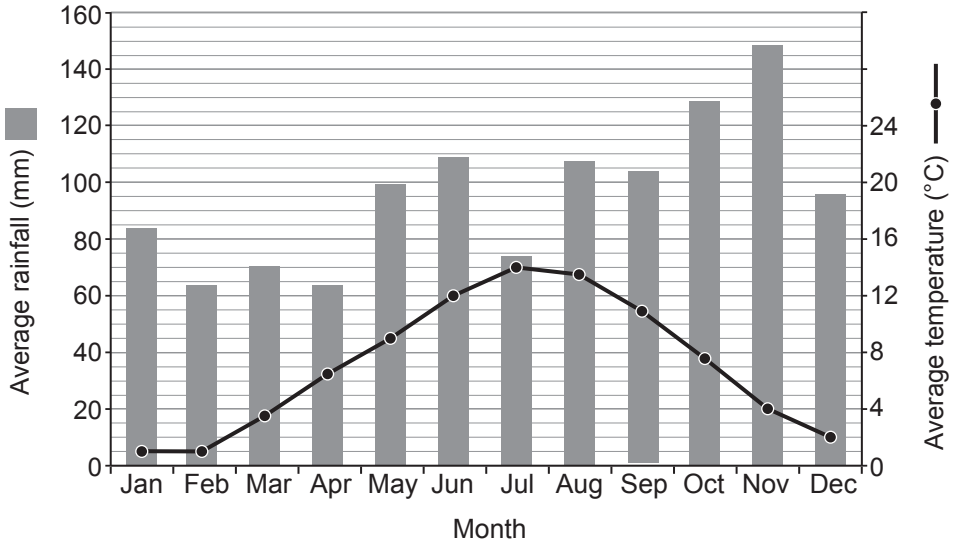

Graph 1.1 – Temperature and rainfall in Cumbria, North West England.

Study **Graph 1.1**.

Choose **three** correct statements from the box below to describe the temperature and rainfall patterns in Cumbria. [3]

	Tick (✓)
The month with the highest rainfall is November.	
The month with the lowest rainfall is January.	
The average rainfall total in Cumbria is 700 mm per year.	
The average temperature range in Cumbria is 13 °C.	
The average rainfall total in Cumbria is 1,160 mm.	

(iv) Give **one** reason why rainfall amounts vary in different parts of the UK. [2]

.....

.....

.....

.....

C111U201 03

© WJEC CBAC Ltd.

Examiner only

(b)

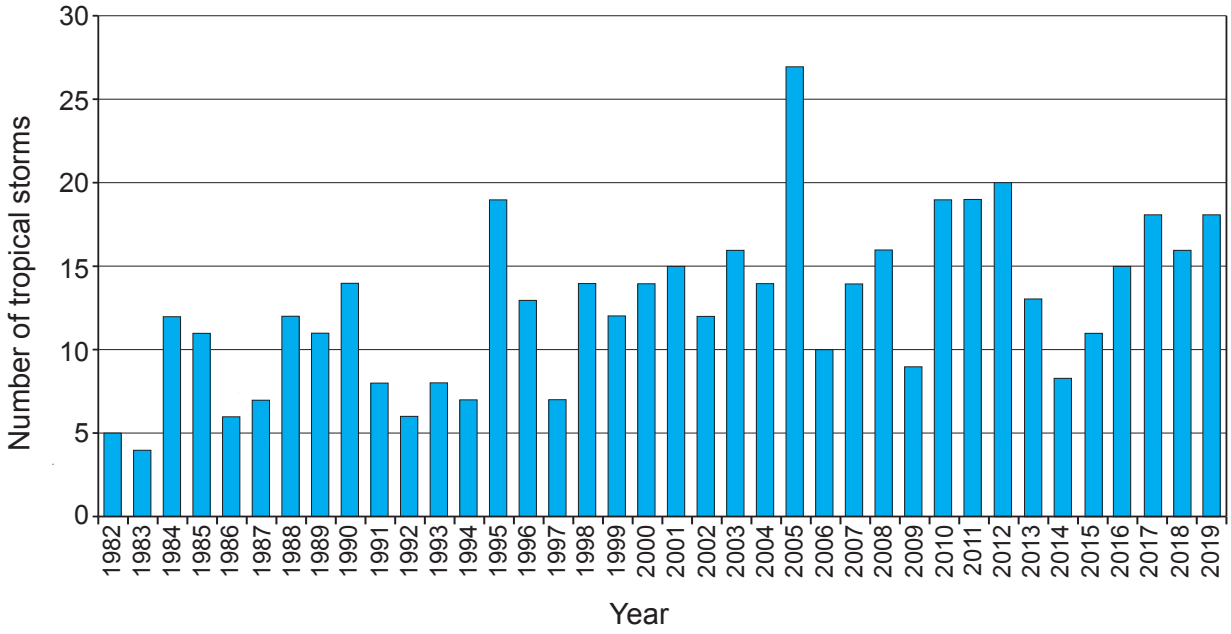

Graph 1.2 – The number of tropical storms in the North Atlantic (1982–2019).

(i) Study **Graph 1.2** below.

Describe how the number of North Atlantic tropical storms changed between 1982 and 2019. [3]

.....

.....

.....

.....

.....

.....

(ii) Give **one** advantage of using bar graphs to represent data. [1]

.....

.....

(iii) Suggest **one** alternative technique to represent the data shown in **Graph 1.2**. [1]

.....

.....

© WJEC CBAC Ltd.

Examiner only

(iv) Low pressure hazards (storms) can have negative impacts on people. Explain why. [6]

.....

.....

.....

.....

.....

.....

.....

.....

.....

.....

.....

.....

Additional space for **1**(b)(iv) only: .....

.....

.....

.....

.....

C111U201 05

© WJEC CBAC Ltd.

Examiner only

(c) (i) Give **one** reason why the intensity of storms might increase over time. [2]

.....

.....

.....

.....

(ii) Give **one** natural cause of climate change. [1]

.....

.....

© WJEC CBAC Ltd.

(d) Study the information in **Resource Box 1.3** about Studland Nature Reserve in Dorset, UK.

Resource Box 1.3

- Rare species of reptiles, birds, plants, and insects are found in Studland.
- Studland is a Site of Special Scientific Interest (SSSI) and is managed by the National Trust.
- 25,000 people per day can visit the beach and dunes in summer.
- Visitors damage the ecosystem with litter, fires and erosion, harming plants and animals.
- The strategies used to manage the area include pathways, fencing off areas, and providing bins and designated areas for barbecues.

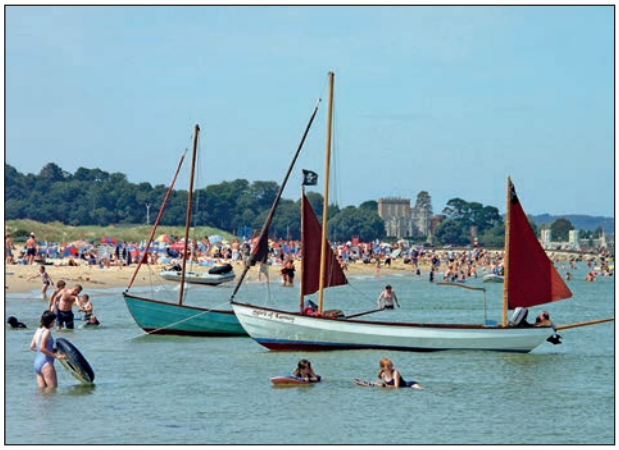

Studland beach in summer

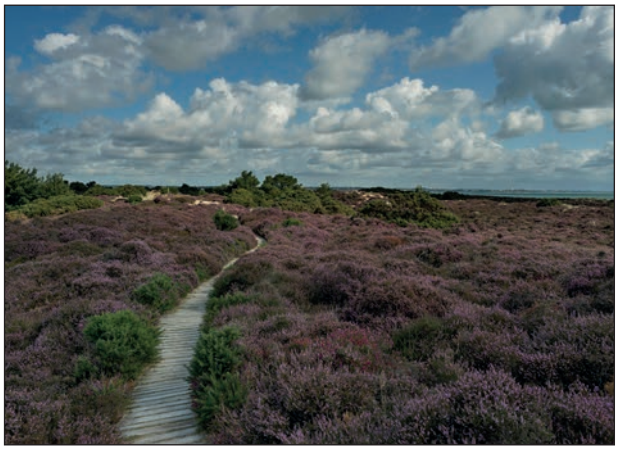

Walkway through Studland sand dunes

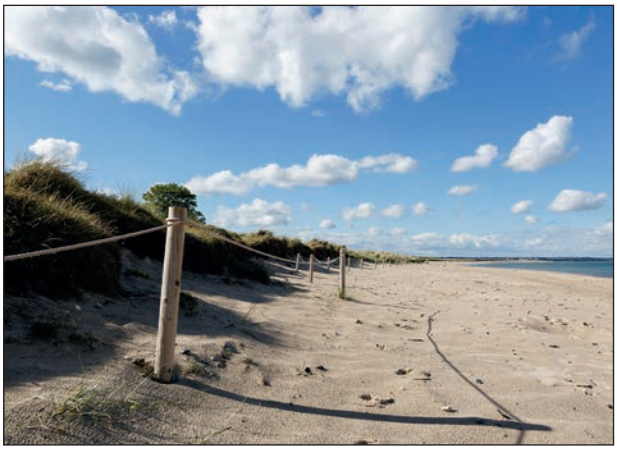

Sand dunes fenced off for protection in Studland

© WJEC CBAC Ltd.

Examiner only

Evaluate the impact of human activity on small-scale ecosystems in the UK. [8]

Your ability to spell, punctuate and use grammar and specialist terminology accurately will be assessed in your answer to this question. [4]

© WJEC CBAC Ltd.

Examiner only

Additional space for **1**(d) only: .....

.....

.....

.....

.....

.....

.....

End of Question 1

Turn to page 18 for Section B

C111U201 09

© WJEC CBAC Ltd.

Examiner only

THEME 6: Development and Resource Issues

If you have answered question 1, **do not** answer this question and turn to page 18 for Section B.

2.

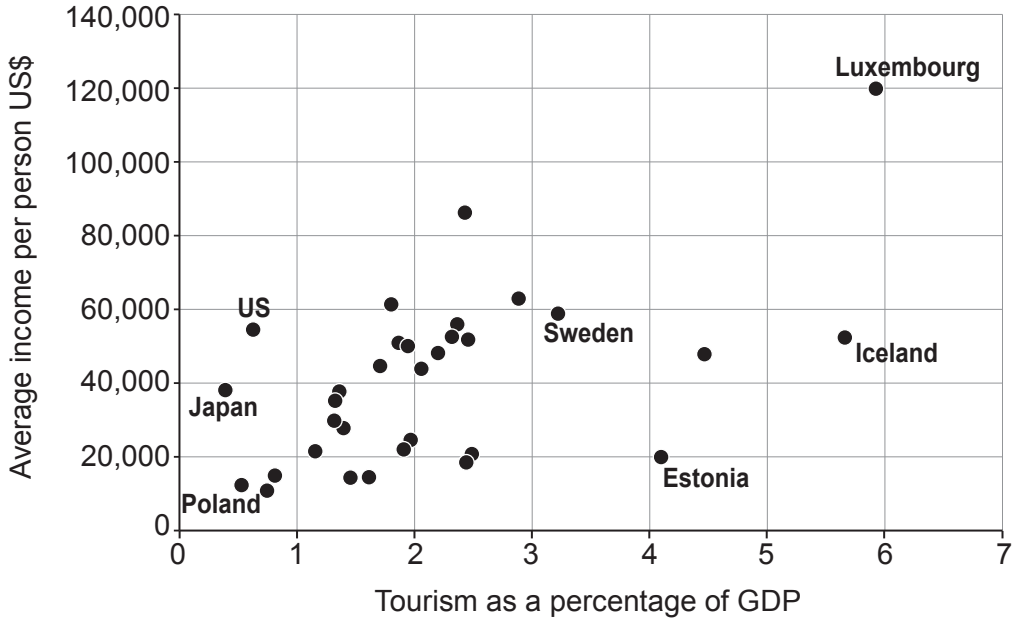

Graph 2.1 – The relationship between a country's average income per person and its percentage of GDP as income from tourists.

(a) Study Graph 2.1.

(i) Plot the point for the UK on **Graph 2.1** using the information in the box below. [2]

Average income US$	Tourism as a percentage of GDP
45,000	1.5

(ii) Describe the relationship between average income and tourism as shown on **Graph 2.1**. [1]

.....

.....

© WJEC CBAC Ltd.

Examiner only

(iii) Give **two** disadvantages of using a scatter graph to present this information. [2]

Disadvantage 1

.....

.....

Disadvantage 2

.....

.....

(b) (i) Give **two** causes of the growth of the global tourist industry. [2]

Cause 1

.....

Cause 2

.....

(ii) Describe how tourism can have negative effects on people. [4]

.....

.....

.....

.....

.....

.....

.....

.....

C111U201 11

© WJEC CBAC Ltd.

Examiner only

(c)

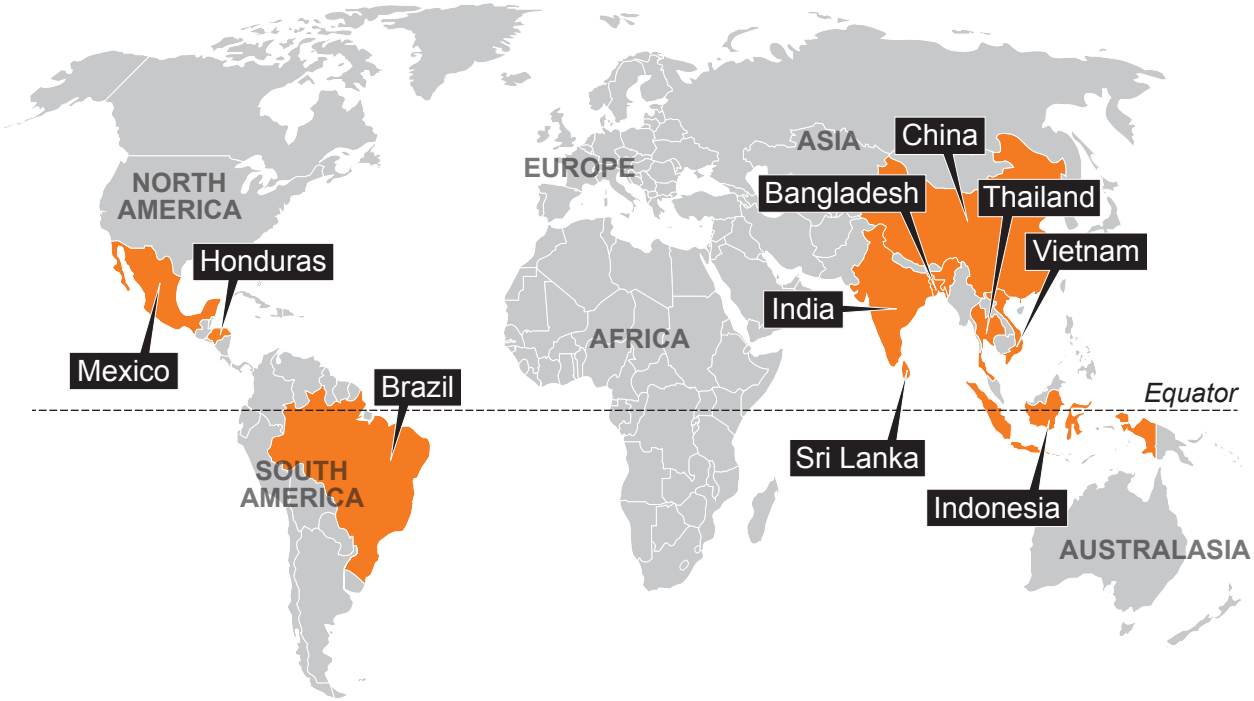

Nike is an MNC (multinational company). Study Map 2.2.

Map 2.2 – Distribution of selected Nike factories.

(i) Describe the distribution of Nike factories shown on **Map 2.2**. [3]

.....

.....

.....

.....

.....

.....

(ii) Give **one** reason why MNCs locate in many different countries. [2]

.....

.....

.....

.....

© WJEC CBAC Ltd.

Examiner only

(iii) Give **two** positive impacts that MNCs can have in the countries in which they locate. [2]

Impact 1

.....

.....

Impact 2

.....

.....

(iv) Give **one** reason why MNCs can have negative impacts in the countries in which they locate. [2]

.....

.....

.....

.....

C111U201 13

(d) (i) Water resources need to be managed sustainably. Explain why. [6]

.....

.....

.....

.....

.....

.....

.....

.....

.....

.....

.....

.....

© WJEC CBAC Ltd.

Examiner only

Additional space for **2**(d)(i) only: .....

.....

.....

.....

.....

(ii) Study the information in **Resource Box 2.3** about the Grand Renaissance Dam (GRD) in Ethiopia.

Resource Box 2.3

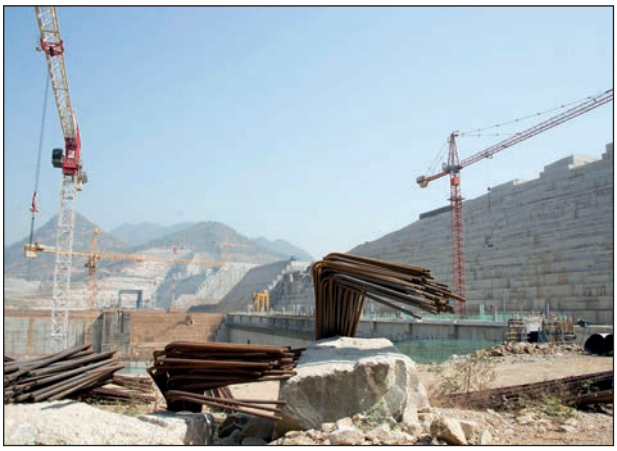

The construction site of the dam

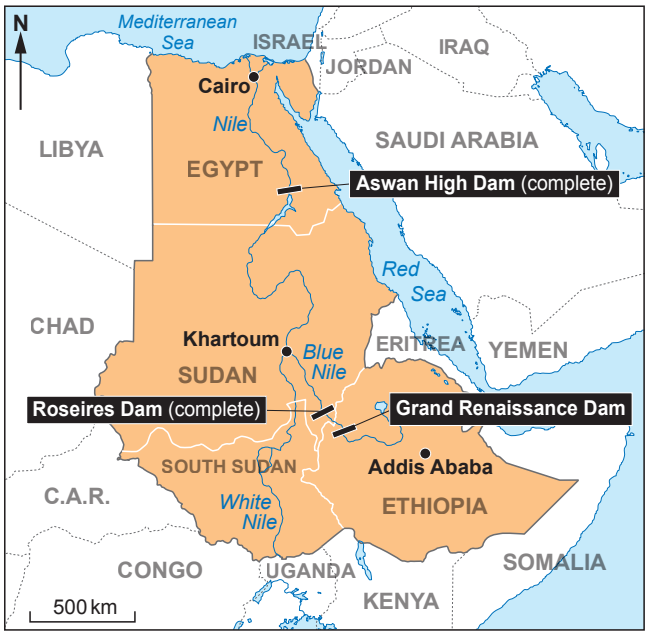

The location of the Grand Renaissance Dam

- The dam is being constructed on the River Nile and will allow Ethiopia to control the flow of the river. Construction is due to be completed in 2023.
- There are concerns about a lack of water flowing downstream (north) from the dam into Egypt.
- Egypt relies on the Nile for transport and for 90% of water supplies. This includes water for agriculture.
- Some people are worried that the dam could lead to conflict between Ethiopia and Egypt.
- Ethiopia, Sudan, South Sudan, Kenya and Eritrea will benefit from the power generated by the dam.
- Serious flooding could also be reduced in Sudan.

© WJEC CBAC Ltd.

Examiner only

Attempts to manage water resources at an international scale create more problems than benefits. How far do you agree? [8]

Your ability to spell, punctuate and use grammar and specialist terminology accurately will be assessed in your answer to this question. [4]

© WJEC CBAC Ltd.

Examiner only

Additional space for **2**(d)(ii) only: .....

.....

.....

.....

.....

End of Question 2

© WJEC CBAC Ltd.

BLANK PAGE

PLEASE DO NOT WRITE ON THIS PAGE

© WJEC CBAC Ltd.

Examiner only

SECTION B: OPTIONS

Answer **one** question in this section.
Choose either Question 3 (Theme 7) or Question 4 (Theme 8)

THEME 7: Social Development

3.

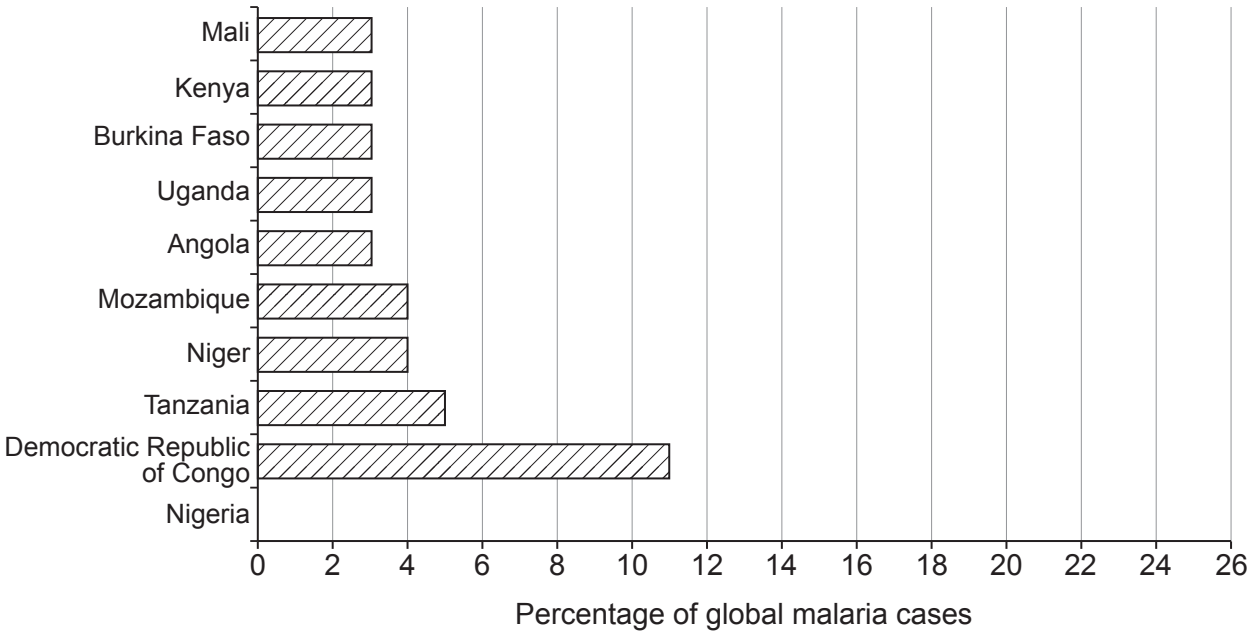

Graph 3.1 – Percentage of global malaria cases.

(a) Study **Graph 3.1**.

(i) **Graph 3.1** shows information about global malaria cases. Complete the graph using the figures for Nigeria in the box below. [1]

Country	Percentage of global malaria cases
Nigeria	24

(ii) Give the percentage of malaria cases for Tanzania. [1]

..... %

© WJEC CBAC Ltd.

Examiner only

(iii) Give **two** ways in which malaria can be tackled. [2]

Way 1

.....

.....

Way 2

.....

.....

(iv) Health indicators can be used as a measure of social development. Explain why. [4]

.....

.....

.....

.....

.....

.....

.....

.....

.....

.....

© WJEC CBAC Ltd.

Examiner only

(b)

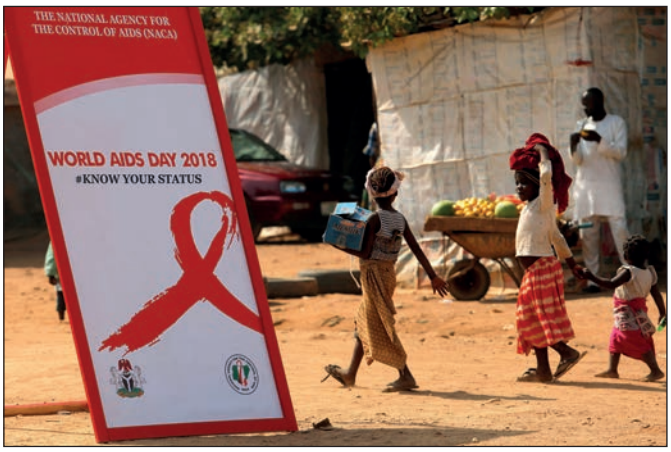

Study the information about HIV in Nigeria in **Resource Box 3.2**.

Resource Box 3.2

- In 2019 in Nigeria, 1.9 million people were living with HIV.
- The GNI in Nigeria in 2019 was US$ 2030. In the UK it was US$ 42,370.
- There were 45,000 deaths linked to HIV / AIDS in 2019.
- 58% of people with HIV were women.
- Nigeria had the second largest HIV rate in the world.
- Very few people with HIV have access to treatment.
- Charities in Nigeria are raising awareness of the need to be tested and treated for HIV and AIDS.
- Young adults are the main target group for these campaigns.
- International organisations such as UNICEF are trying to support the Nigerian government with testing and treatment for children.

Campaign on World AIDS Day in Nigeria

HIV can be easily tackled in sub-Saharan countries such as Nigeria. To what extent do you agree? [8]

.....

.....

.....

.....

.....

.....

© WJEC CBAC Ltd.

Examiner only

Additional space for **3**(b) only:

End of Question 3

© WJEC CBAC Ltd.

Examiner only

THEME 8 – Environmental Challenges

If you have answered Question 3, **do not** answer this question.

4.

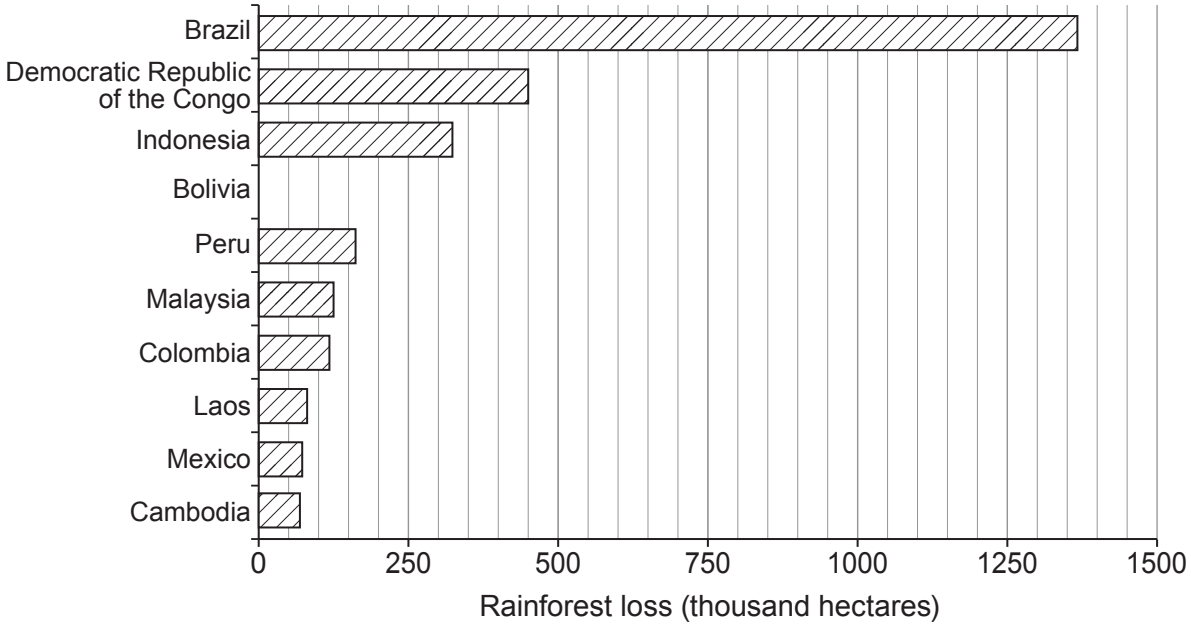

Graph 4.1 – Area of rainforest loss in selected countries in 2019 (thousand hectares).

(a) Study the information in **Graph 4.1**.

(i) Complete the **Graph 4.1** using the figures for Bolivia below. [1]

Country	Area of rainforest loss in 2019 (thousand hectares)
Bolivia	300

(ii) Give the number of hectares of rainforest loss for Democratic Republic of the Congo.

[1]

..... thousand hectares

© WJEC CBAC Ltd.

Examiner only

(iii) Give **two** human activities which cause rainforest destruction. [2]

Activity 1

.....

.....

Activity 2

.....

.....

(iv) Increasing consumerism has negative impacts on the environment. Explain why. [4]

.....

.....

.....

.....

.....

.....

.....

.....

© WJEC CBAC Ltd.

Examiner only

(b)

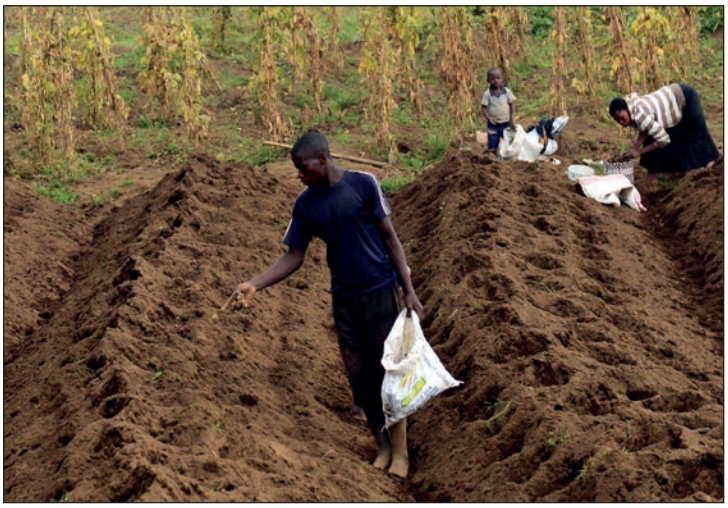

Study the information in **Resource Box 4.2** about the impact of climate change in Democratic Republic of the Congo (DRC).

Resource Box 4.2

- The GNI in Democratic Republic of the Congo (DRC) in 2019 was US$ 520. In the UK it was US$ 42,370.
- In DRC, people often experience hunger, epidemics, and political instability.
- These conditions are likely to get worse because of the impacts of climate change.
- The effects of climate change in DRC are likely to include food and water shortages and rising temperatures.
- DRC is ranked as the 12th most vulnerable country globally to climate change, and the 5th least prepared.
- Organisations (government and NGOs) are working with local communities in DRC to help them cope with the effects of climate change.
- Projects include tree planting to provide shade, protect water supplies and prevent soil erosion.

Small-scale farming project to protect the environment and livelihoods

The impacts of climate change can be easily managed in countries such as Democratic Republic of the Congo (DRC). To what extent do you agree? [8]

.....

.....

.....

.....

.....

© WJEC CBAC Ltd.

Examiner only

Additional space for **4**(b) only:

End of Question 4

END OF PAPER

© WJEC CBAC Ltd.

Question number	Additional page, if required. Write the question number(s) in the left-hand margin.	Examiner only

© WJEC CBAC Ltd.

Question number	Additional page, if required. Write the question number(s) in the left-hand margin.	Examiner only

© WJEC CBAC Ltd.

BLANK PAGE

PLEASE DO NOT WRITE ON THIS PAGE

© WJEC CBAC Ltd.